Energy at Home

ACTIVITY THREE

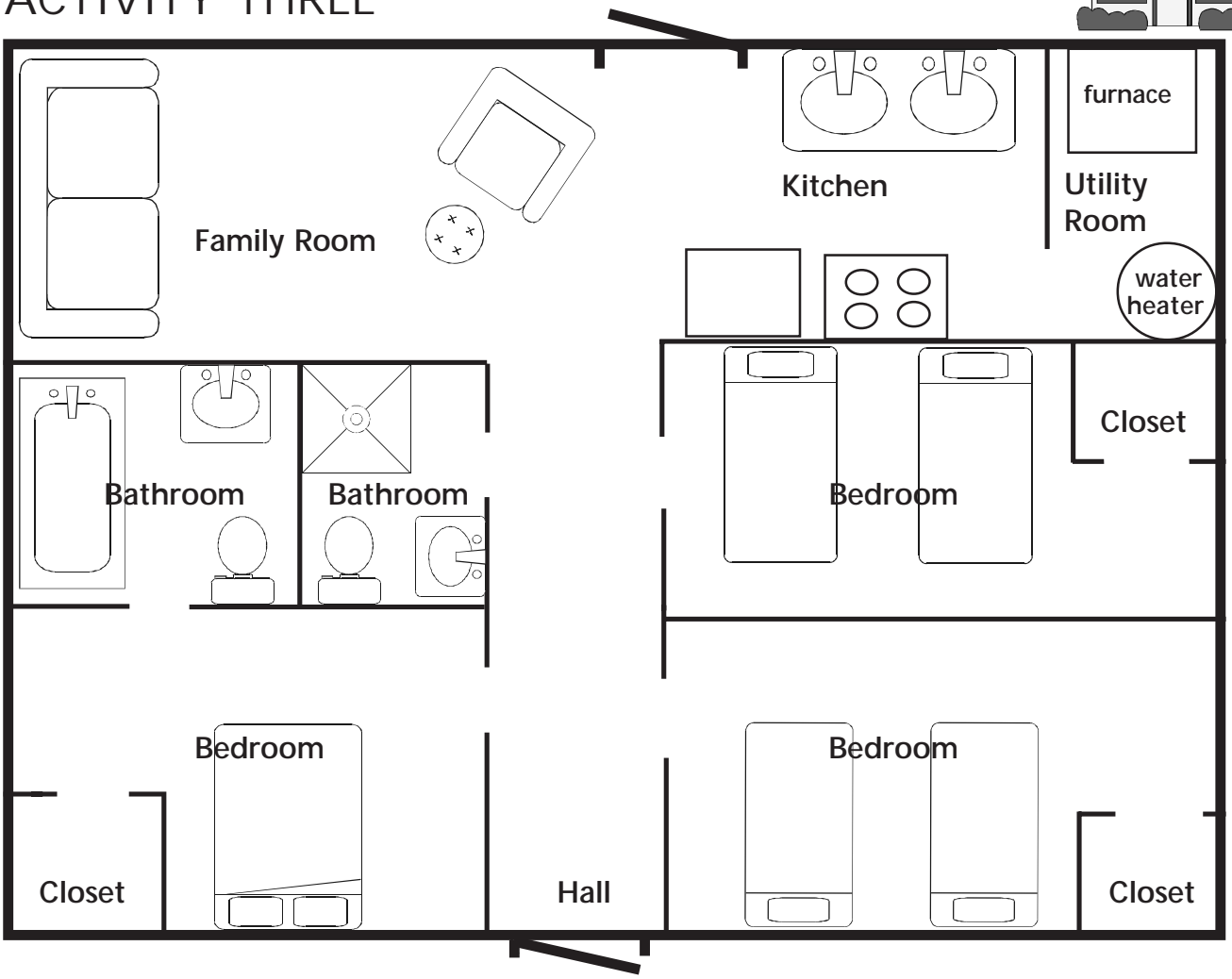

1. How many live in this house *(count the pillows on the beds)*? _____
2. Each bathroom has two . How many are in all the bathrooms? _____
3. Each bedroom has two and each closet has one . How many in all? _____
4. The family room, kitchen, utility room, and hall each have one . How many are there in the whole house? _____
5. Each uses a for four hours each day. How many hours a day are the used in all? _____
6. Each uses ten cents ($0.10) worth of electricity per hour. How much does the family pay for electricity for every day? _____
7. Four take showers every day and two take baths. Each shower uses 10 gallons of and each bath uses 20 gallons. The family also uses 20 gallons of to wash dishes. How many gallons of are used each day? _____